Year 2 Plants

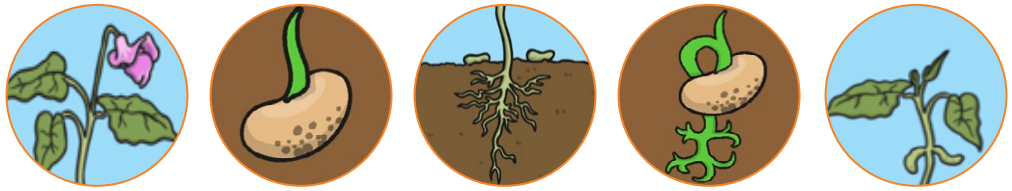

Put these stages of the life cycle of a bean into the right order.

flower germination seed dispersal roots leaves

1. _____ 4. _____

2. _____ 5. _____

3. _____

Draw a line from each word to match it to its meaning.

germination	grows upwards from the seed or plant to find sunlight
shoot	when a plant grows new shoots
sprout	when seeds move away from the parent plant
seed dispersal	when a seed soaks up water and swells and a new plant bursts from the shell

Why do plants make seeds?

_____

_____

_____

_____

Fill in the missing letters to spell what plants need to grow healthily.

w__t__r r__g__t t__m__e__a__u__e

l__g__t nu__r__t__o__

REGENT STUDIES
Focused education on life's walk!
www.regentstudies.com

Year 2 Plants

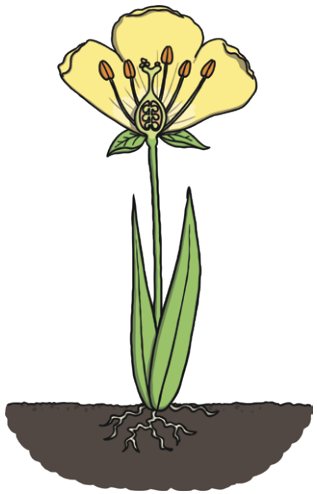

Draw a line from each part of the plant to show what job it does.

absorbs water and anchors the plant	makes seeds

carries water to different parts of the plant	uses sunlight to make food for the plant

Circle which of these plants you think will grow the best.

A plant on a windowsill that is watered once a day.

A plant in a cupboard that is watered once a day.

A plant on a windowsill that is watered once a month.

A plant in a cupboard that is watered once a month.

Write true or false next to each statement.

Plants need water to grow well.

_____

Plants grow well in dark places.

_____

Plants can make their own food.

_____

Why might a plant not grow very well?

_____

_____

_____

_____

_____

_____

_____

REGENT STUDIES
Focused education on life's walk!
www.regentstudies.com

Year 2 Plants Answers

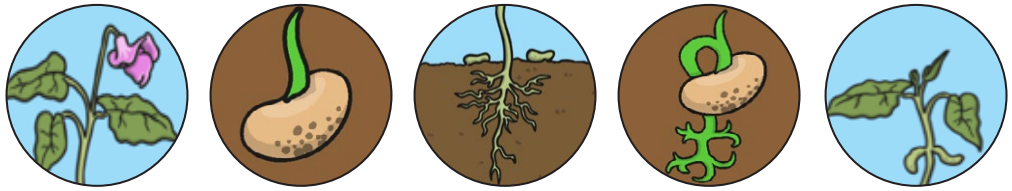

Put these stages of the life cycle of a bean into the right order.

flower germination seed dispersal roots leaves

1. **germination**
2. **roots**
3. **leaves**
4. **flowers**
5. **seed dispersal**

Draw a line from each word to match it to its meaning.

germination	grows upwards from the seed or plant to find sunlight
shoot	when a plant grows new shoots
sprout	when seeds move away from the parent plant
seed dispersal	when a seed soaks up water and swells and a new plant bursts from the shell

Why do plants make seeds?

Plants produce seeds to grow new plants and ensure the species continues.

Fill in the missing letters to spell what plants need to grow healthily.

w**a**t**e**r r**i**g**h**t t**e**m**p**er**a**t**u**re

l**i**g**h**t nu**t**r**i**t**i**o**n**

REGENT STUDIES
Focused education on life's walk!
www.regentstudies.com

Year 2 Plants Answers

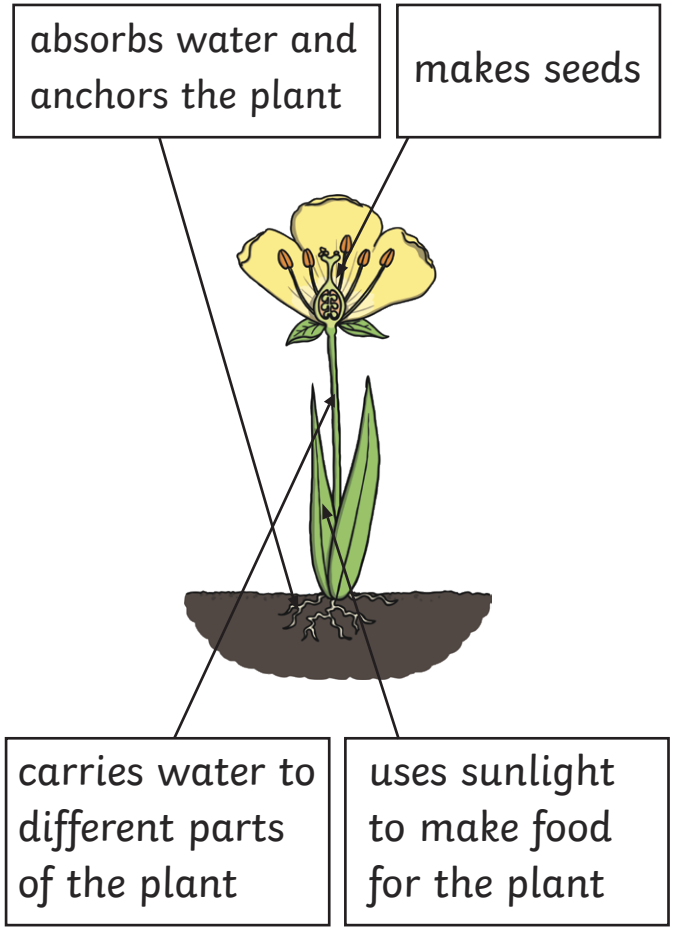

Draw a line from each part of the plant to show what job it does.

Circle which of these plants you think will grow the best.

A plant on a windowsill that is watered once a day.

A plant in a cupboard that is watered once a day.

A plant on a windowsill that is watered once a month.

A plant in a cupboard that is watered once a month.

Write true or false next to each statement.

Plants need water to grow well.

true

Plants grow well in dark places.

false

Plants can make their own food.

true

Why might a plant not grow very well?

Reasons could include:

- **not having enough water/ too much water**
- **not having enough light**
- **being too hot or too cold**
- **not being planted in the right place**

REGENT STUDIES
Focused education on life's walk!
www.regentstudies.com